Find $\frac{1}{2}$

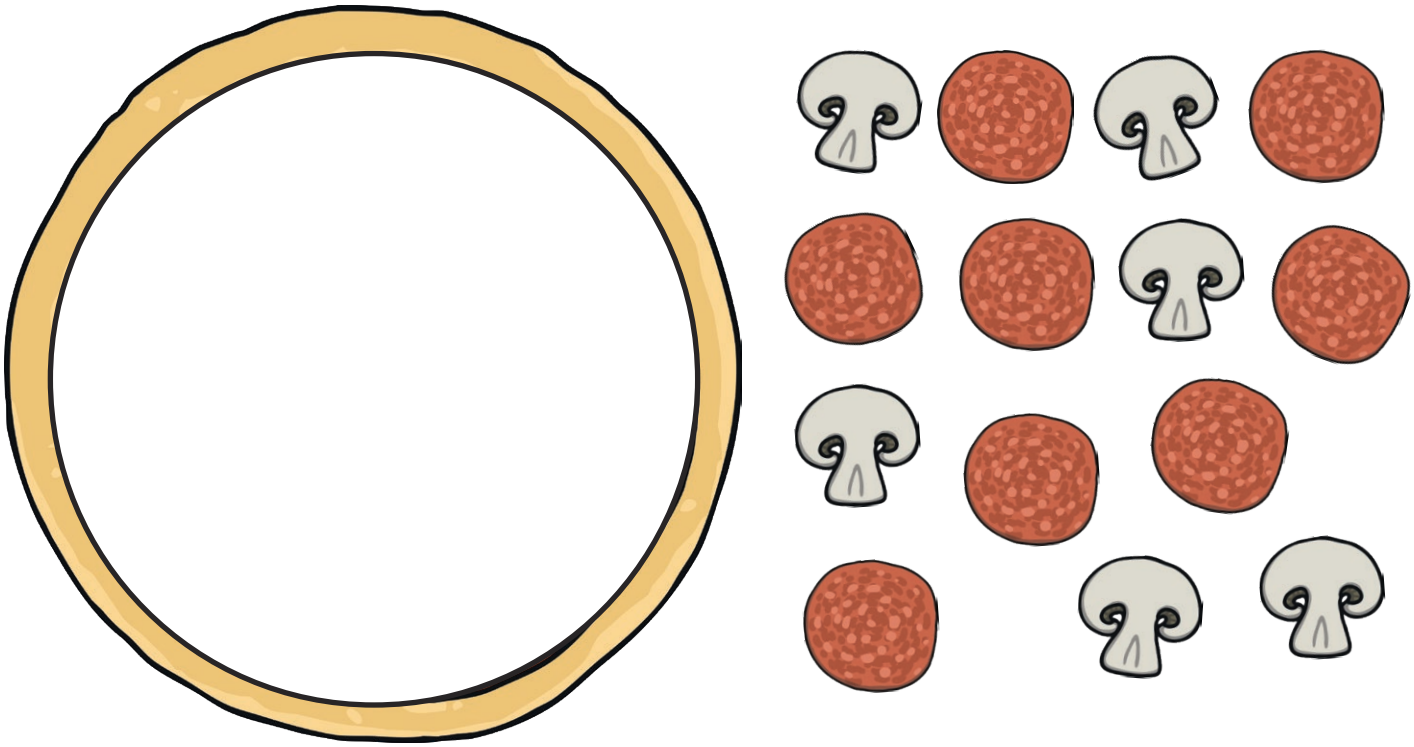

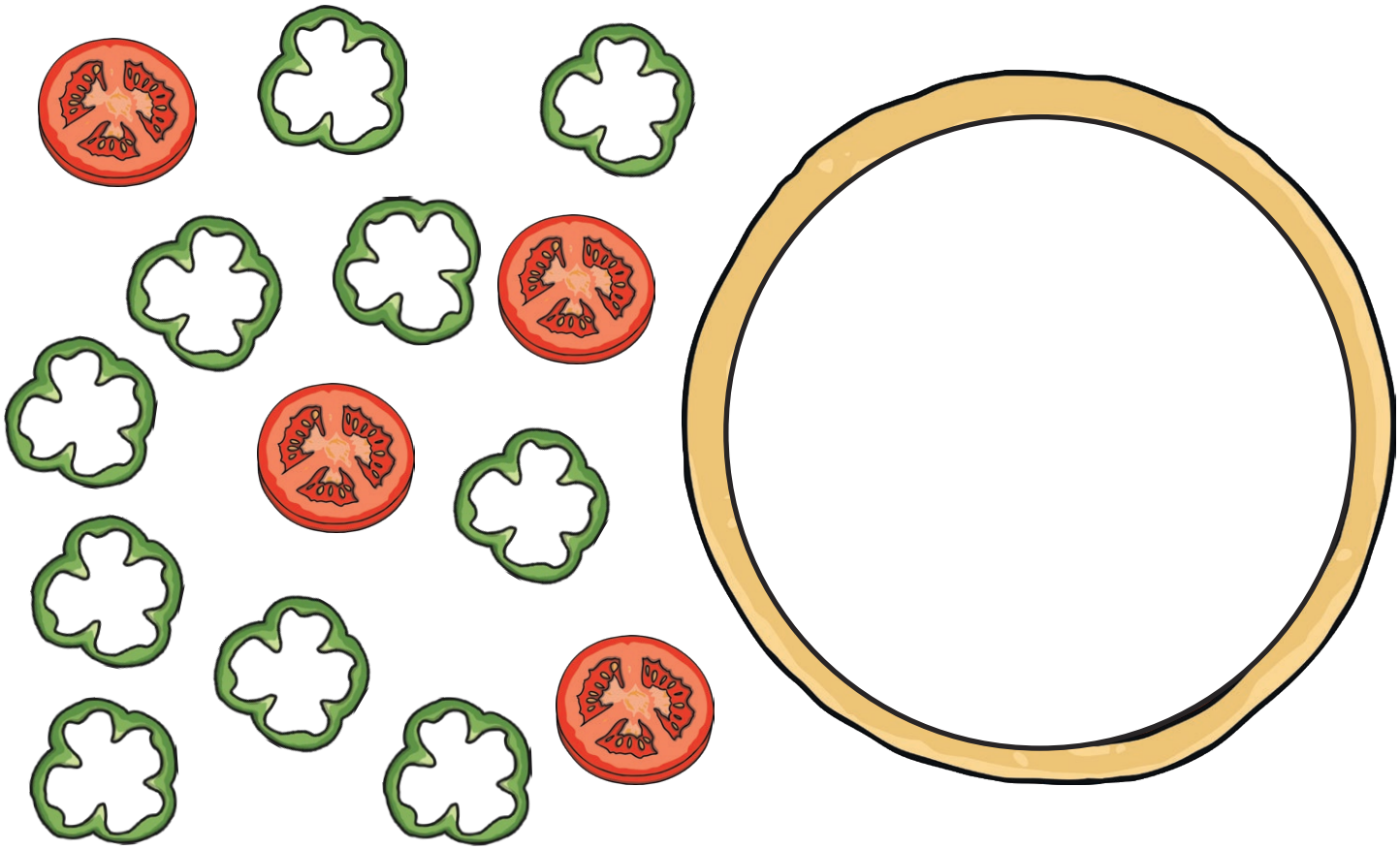

Can you draw half of the toppings on each half of the pizzas?

Can you colour $\frac{1}{2}$ of each shape red and $\frac{1}{2}$ of each shape green?

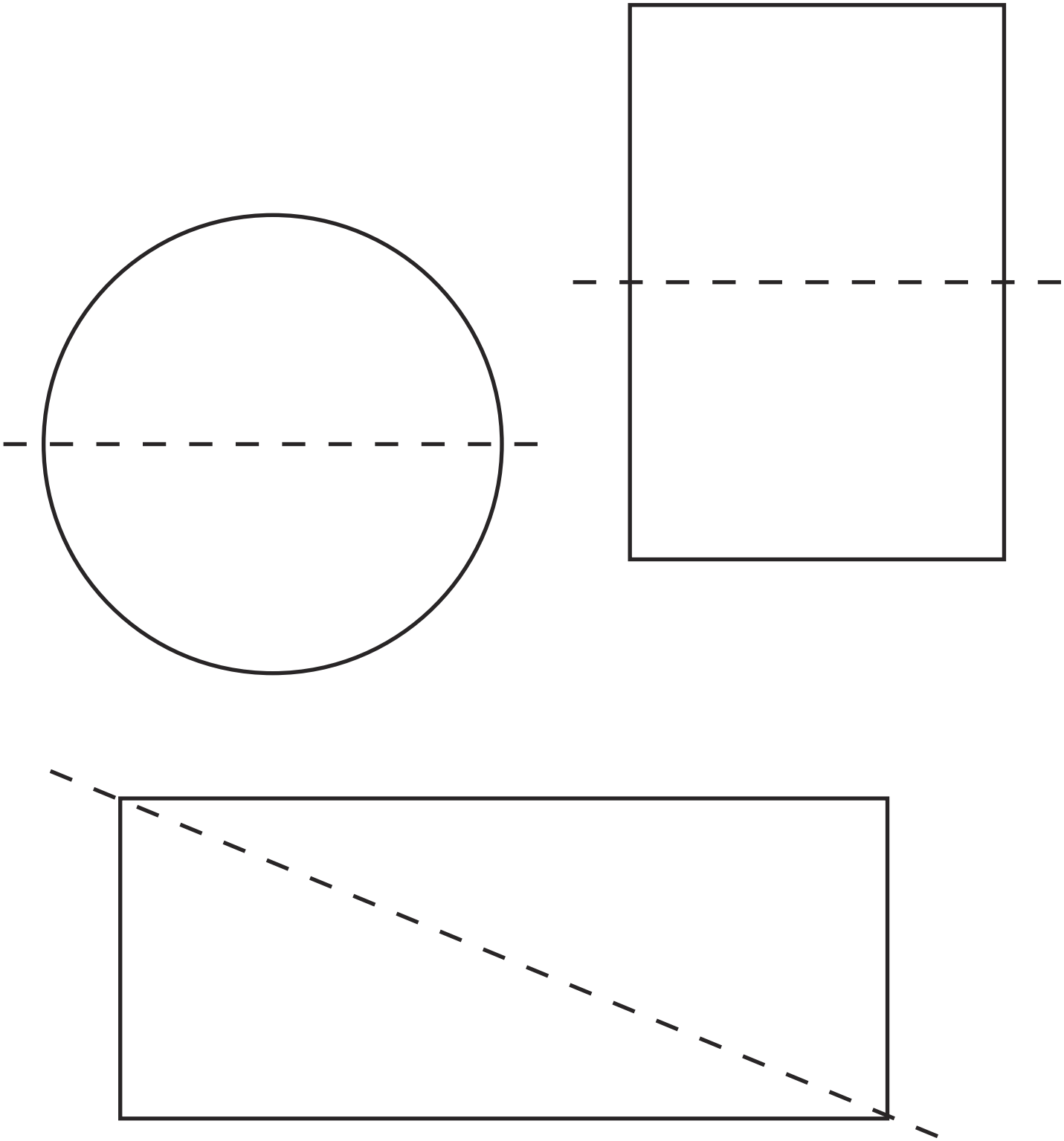

How much of each shape is coloured in?